



Name : _____

Date: _____

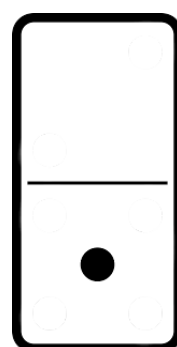


NUMBERS

1. Count to 10:

One	1
Two	2
Three	3
Four	4
Five	5


Six	6
Seven	7
Eight	8
Nine	9
Ten	10

2. Fill the domino's :



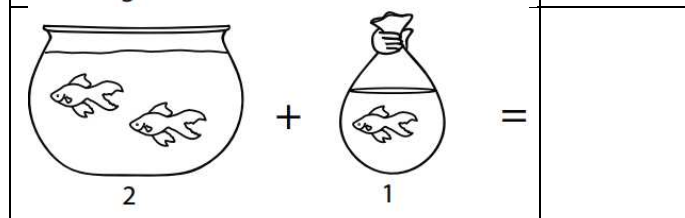
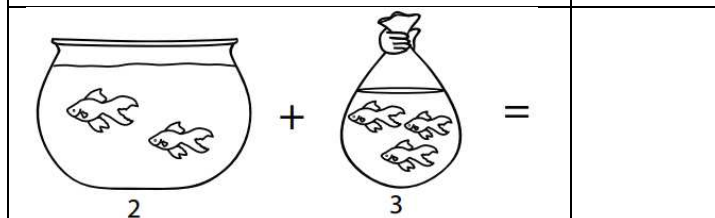
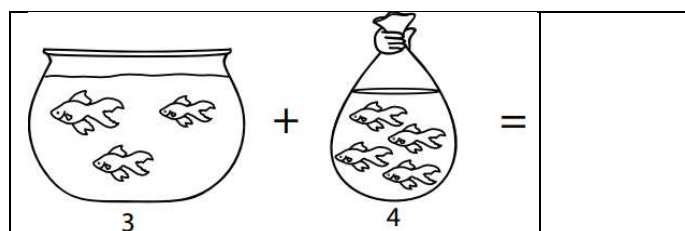
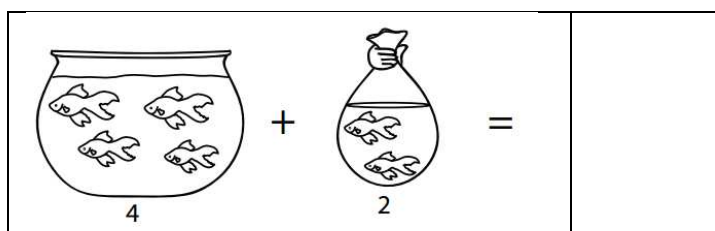


3. How many are there?



How many  ? _____

4. Addition fish:



5. Subtraction egg:

